Urinary Lab

In this lab students will learn to identify structures of the urinary system. Use your textbook to identify and label the structures of the urinary system listed below. Watch the video that is associated with this lab. ***Only the terms provided in the lab PDF will receive credit on lab quizzes and exams.**

Activity One: Urinary System

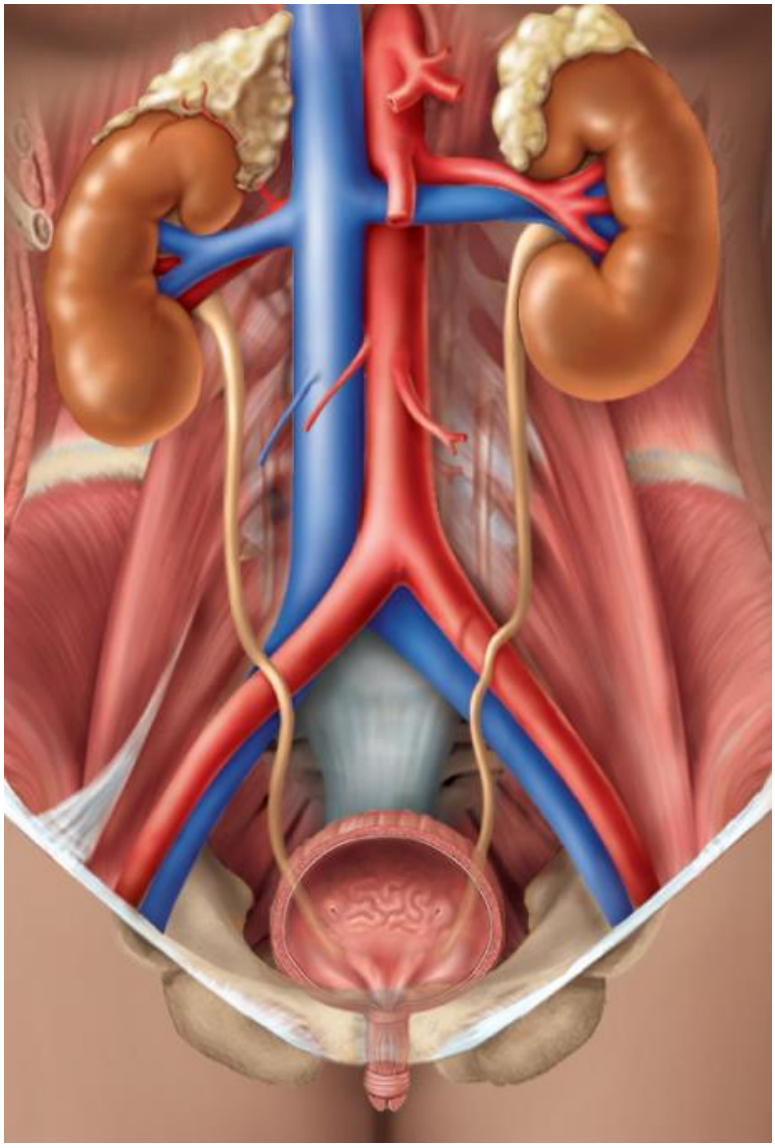

Please identify and label the following urinary structures listed below. Use your textbook to complete this activity.

__ Right adrenal gland (not part of this system)
__ Left adrenal gland (not part of this system)
__ Right kidney
__ Left kidney
__ Right renal artery
__ Left renal artery
__ Right renal vein
__ Left renal vein
__ Right ureter
__ Left ureter
__ Urinary bladder

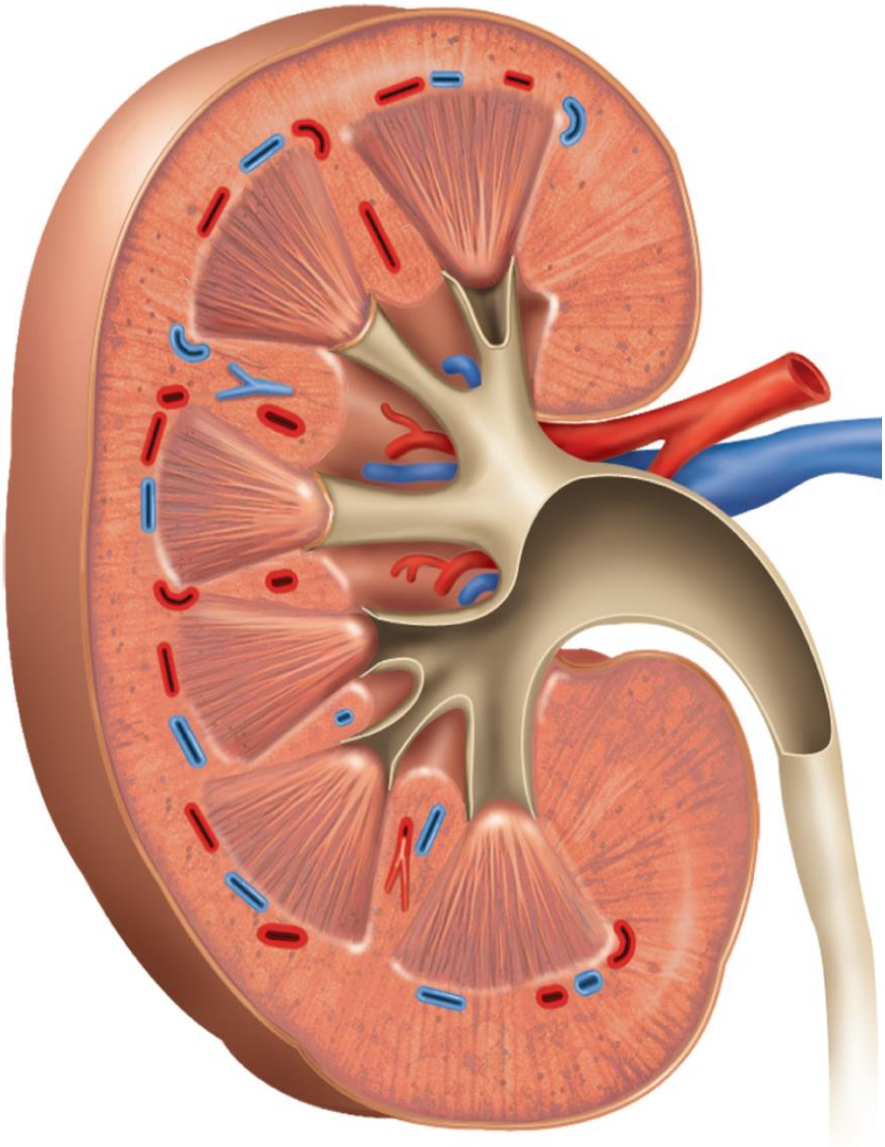

KIDNEY

__ Renal artery
__ Renal vein
__ Fibrous capsule
__ Renal cortex
    __ Renal column
__ Renal medulla
    __ Renal pyramid
__ Minor calyx
__ Major calyx
__ Renal pelvis
__ Ureter

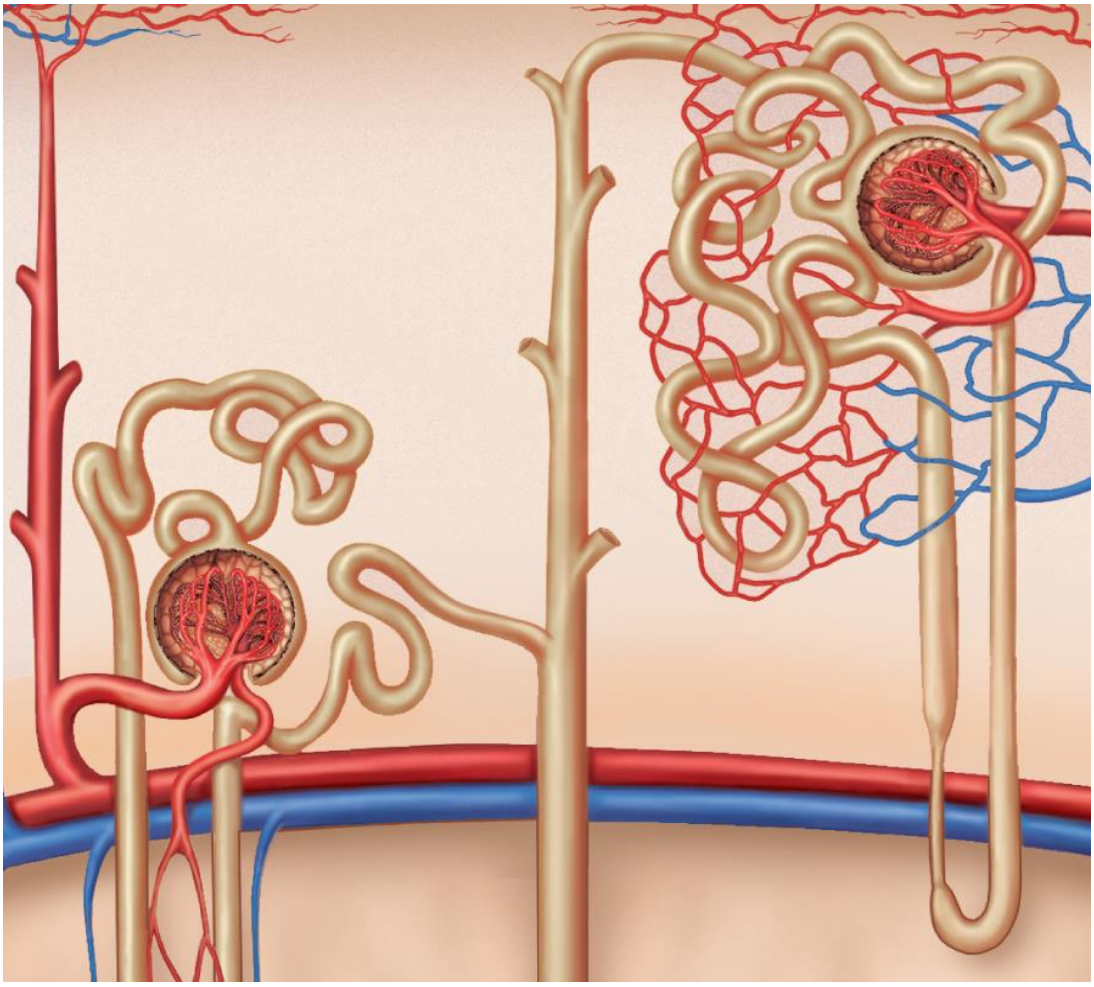

NEPHRON

__ Afferent arteriole
__ Efferent arteriole
__ Glomerulus
__ Glomerular capsule
__ Proximal convoluted tubule
__ Nephron loop
    __ Descending limb
    __ Ascending limb
__ Distal convoluted tubule
__ Collecting duct
__ Peritubular capillaries

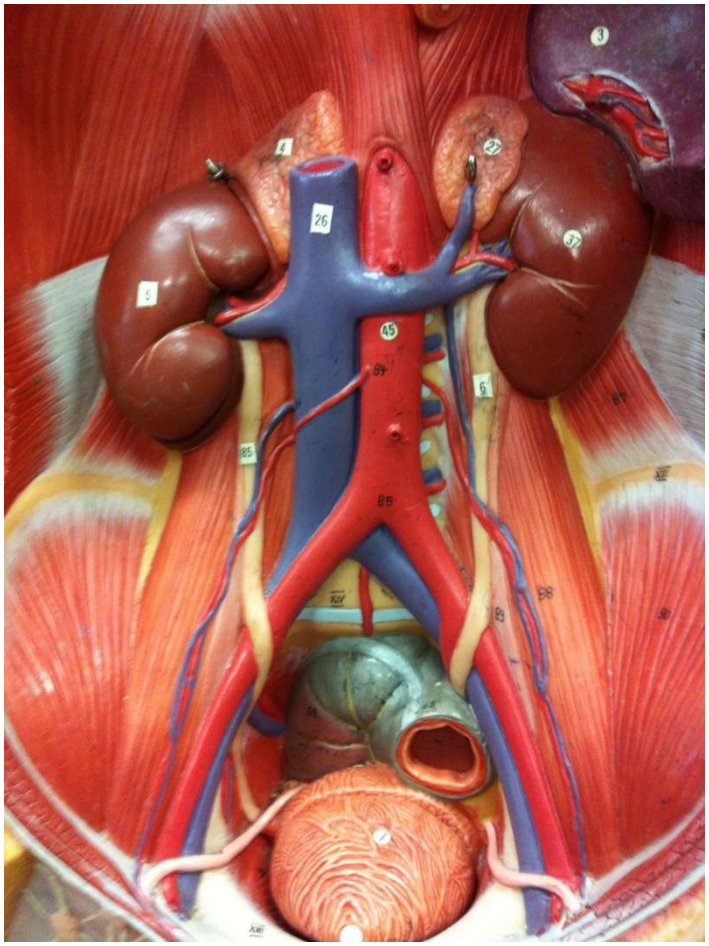

Activity Two: Urinary System (Model)
Please identify and label the following structures of the urinary system (same as above) on the models below. Watch the Urinary Lab Video to help you complete this activity.

URINARY SYSTEM
__ Right adrenal gland (not part of this system)
__ Left adrenal gland (not part of this system)
__ Right kidney
__ Left kidney
__ Right renal artery
__ Left renal artery
__ Right renal vein
__ Left renal vein
__ Right ureter
__ Left ureter
__ Urinary bladder

KIDNEY
__ Renal artery
__ Renal vein
__ Fibrous capsule
__ Renal cortex
    __ Renal column
__ Renal medulla
    __ Renal pyramid
__ Minor calyx
__ Major calyx
__ Renal pelvis
__ Ureter

NEPHRON
__ Afferent arteriole
__ Efferent arteriole
__ Glomerulus
__ Glomerular capsule
__ Proximal convoluted tubule
__ Nephron loop
    __ Descending limb
    __ Ascending limb
__ Distal convoluted tubule
__ Collecting duct
__ Peritubular capillaries

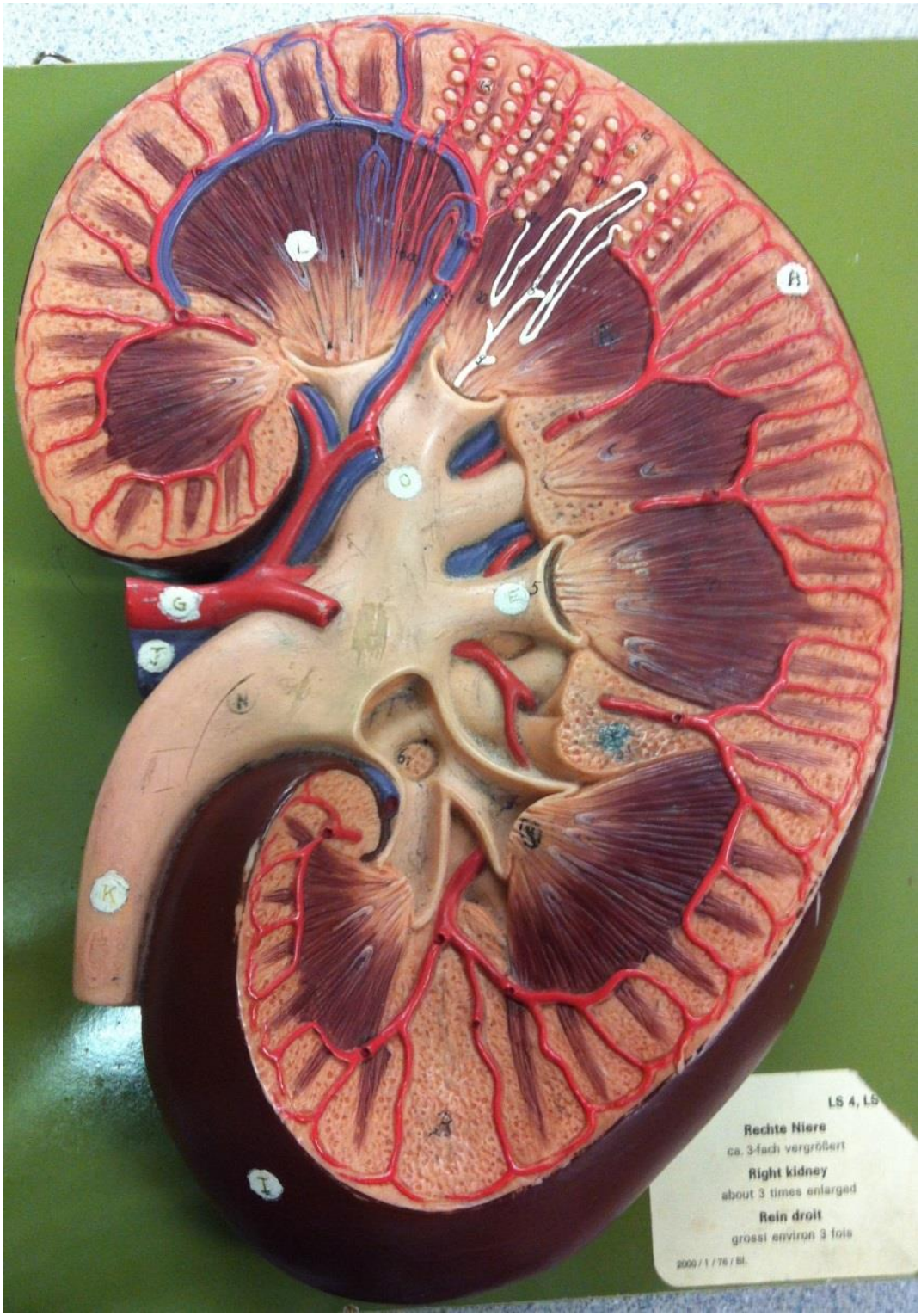
LS 4, LS
Rechte Niere
ca. 3-fach vergrößert
Right kidney
about 3 times enlarged
Rein droit
grossi environ 3 fois
2000 / 1 / 76 / Bl.

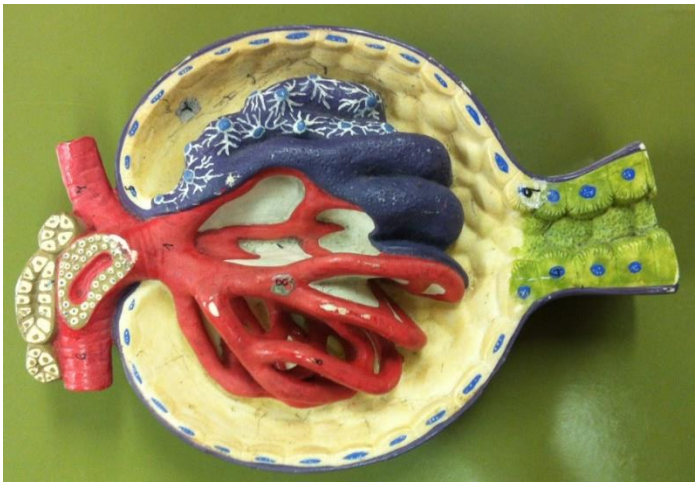

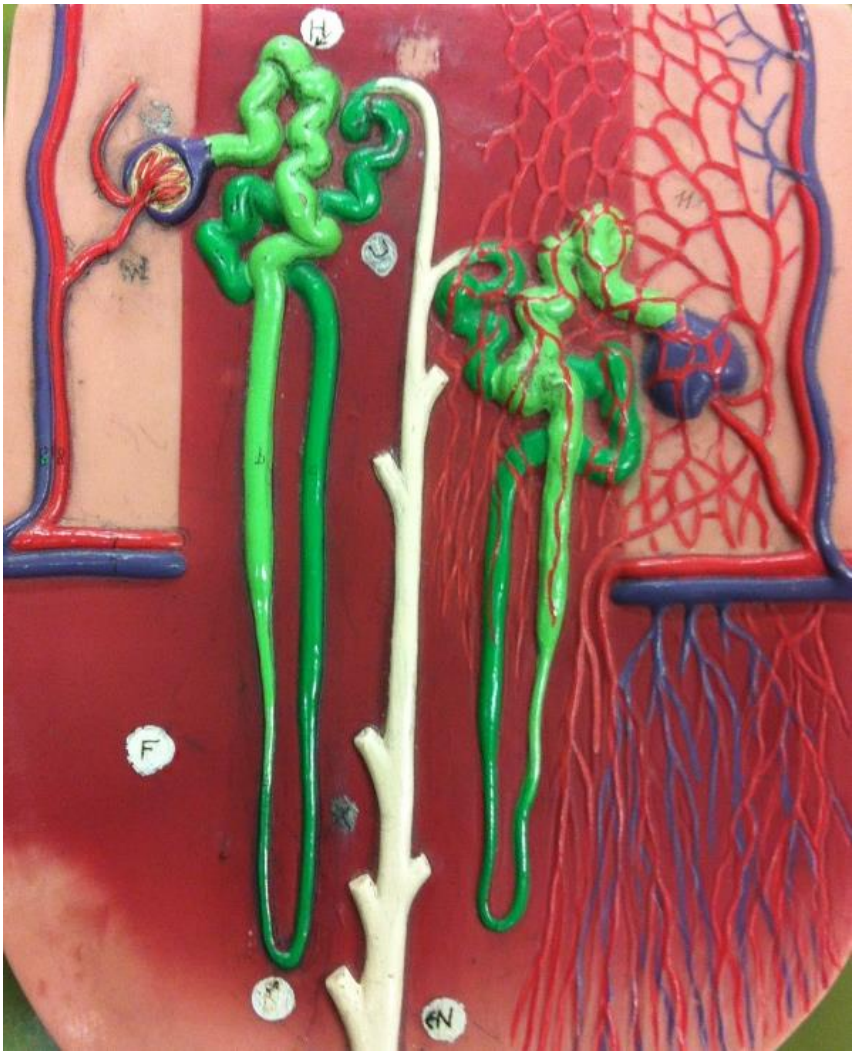
H
U
F
GN